Name:_____ Date:_____

SHADED SHAPE WORKSHEET

Find the fractions below on the Equivalent Fraction Hop mat and shade in the shapes to match!

$\frac{2}{3}$

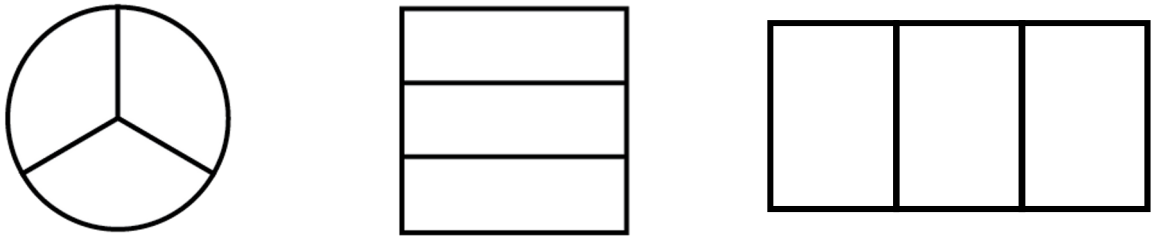

$\frac{8}{10}$

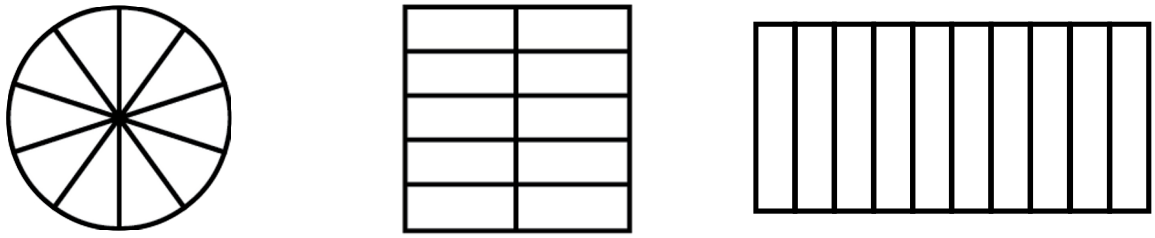

$\frac{5}{6}$

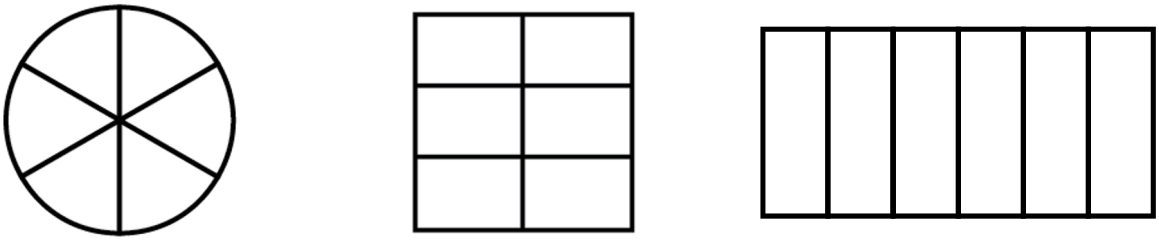

$\frac{1}{4}$

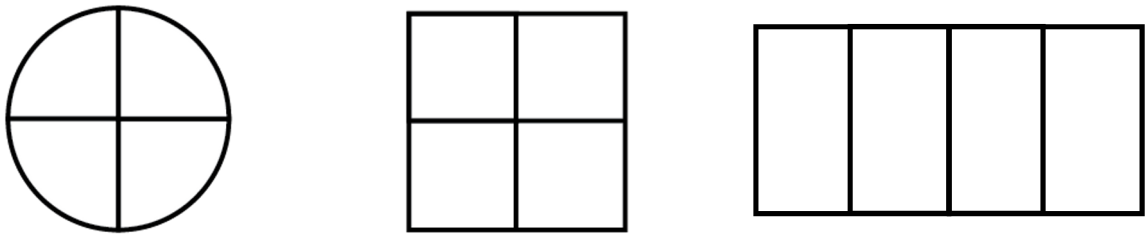

$\frac{4}{5}$

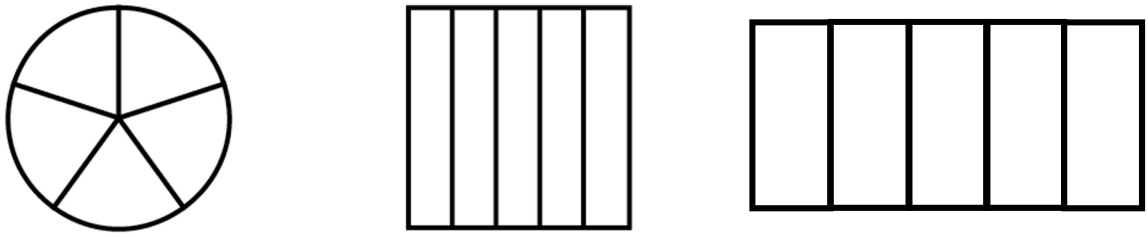

© Math & Movement 2019

Find the fractions below on the Equivalent Fraction Hop mat and shade in the shapes to match!

$\frac{4}{7}$

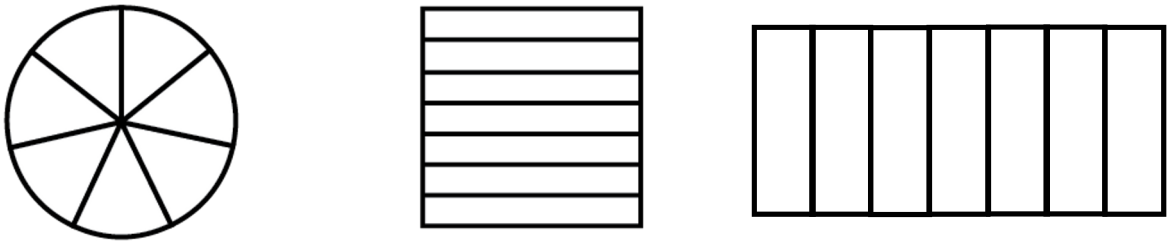

$\frac{4}{10}$

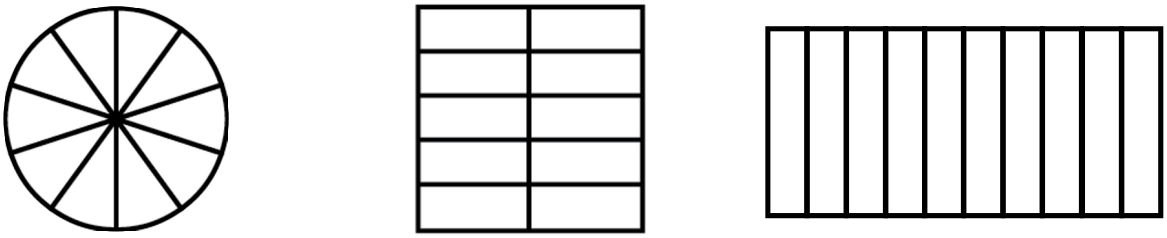

$\frac{6}{8}$

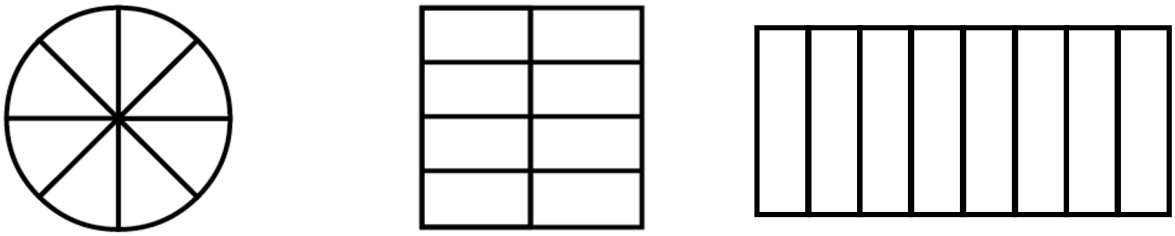

$\frac{1}{2}$

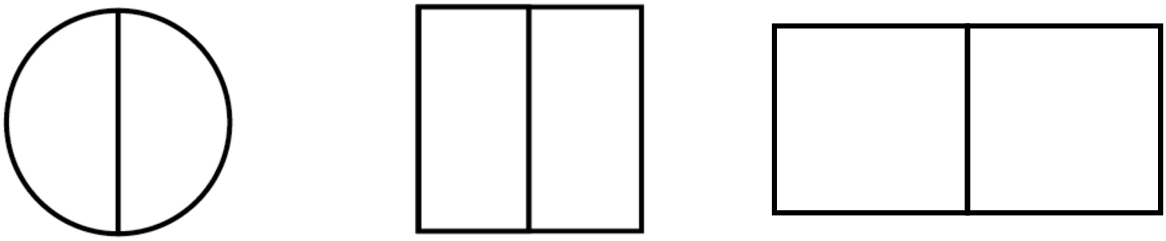

$\frac{6}{9}$

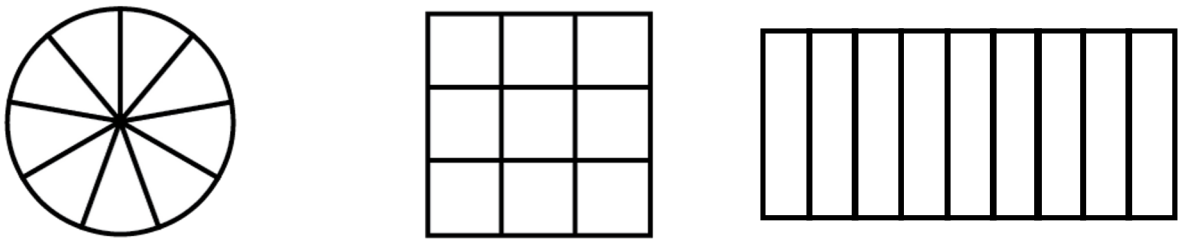

$\frac{3}{6}$

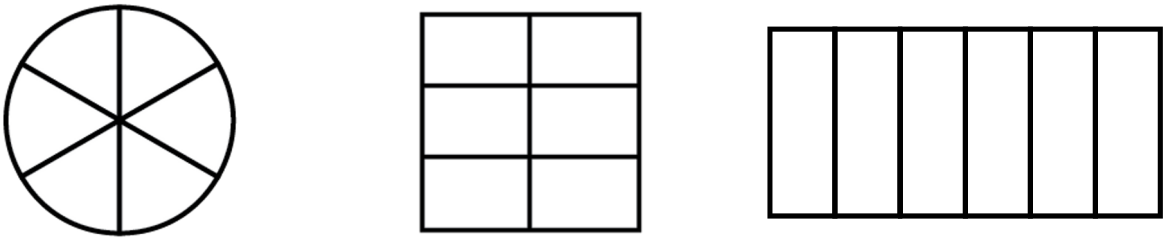

© Math & Movement 2019